Maths All Around Us

Maths in My Home

1. Counting in my house

   a) Bedrooms: _____

   b) Bathrooms: _____

   c) Windows: _____

   d) Doors: _____

2. Use 2D shapes to draw a picture of your house. Have you used any squares, rectangles, triangles or circles?

3. Go to your fridge. Can you find something that is full, something that is half full and something that is empty?

4. Who is the tallest in your house? Draw them. Who is the shortest in your house? Draw them.

5. Can you find a pattern in your house? Draw it below.

6. What happens in your house on a Saturday morning and on a Sunday evening?

Saturday Morning

Sunday Morning

7. Which is the favourite colour in your house? Colour a square for each vote.